Nombre: _____ Fecha: _____

Grupos de 10

Haz círculos cada 10 elementos.

Escribe cuántas Decenas y Unidades hay.

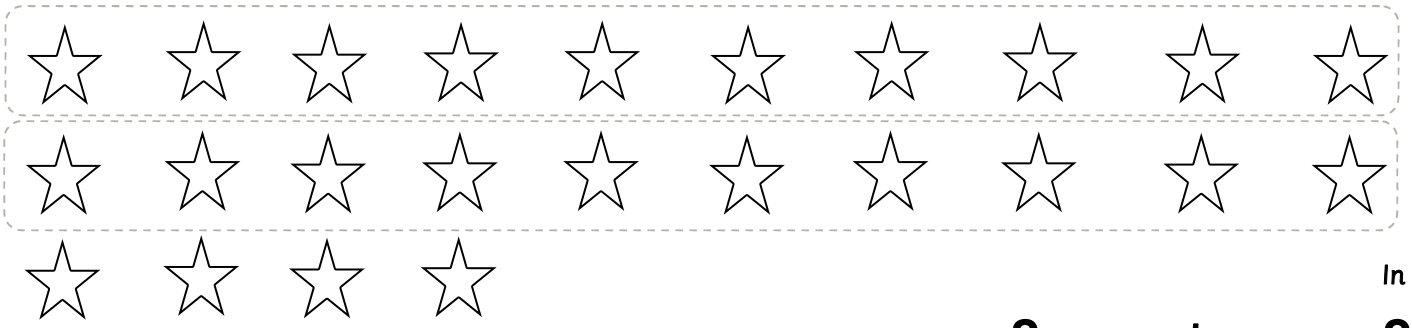

¿Cuántos hay?

In all

2 tens + **4** ones = **24**

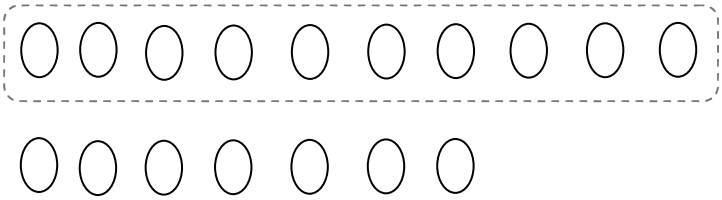

____ Decenas + ____ Unidades = _____

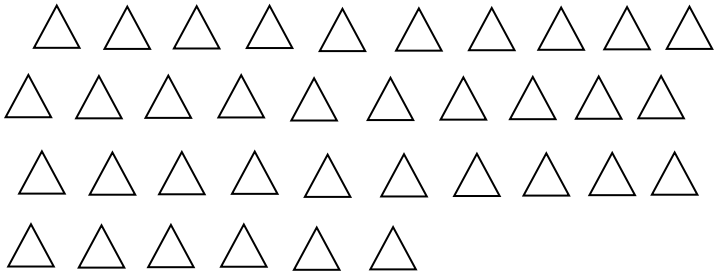

____ Decenas + ____ Unidades = _____

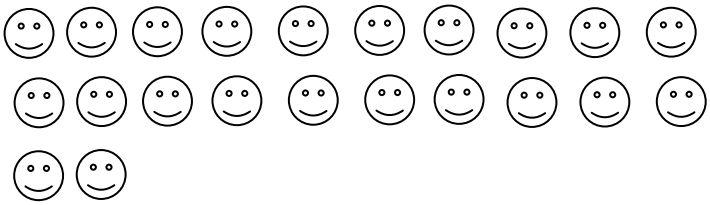

____ Decenas + ____ Unidades = _____

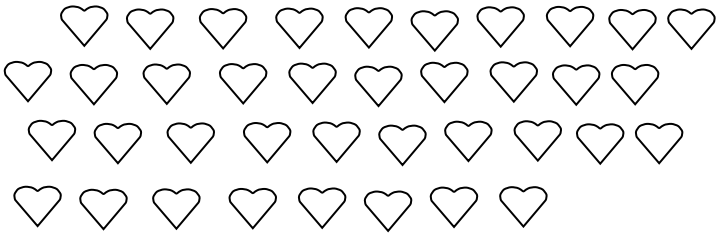

____ Decenas + ____ Unidades = _____

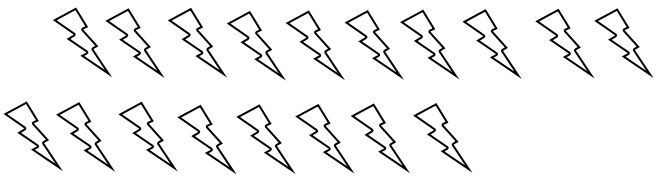

____ Decenas + ____ Unidades = _____

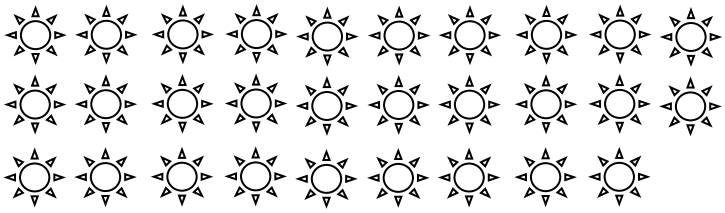

____ Decenas + ____ Unidades = _____